Check Up

Multimedia Go to *Vernier Calliper* activity to attempt some measurements using a vernier calliper yourself. If you are unable to access this activity, complete the following.

1. State the measurement shown on each of the following callipers.

a.

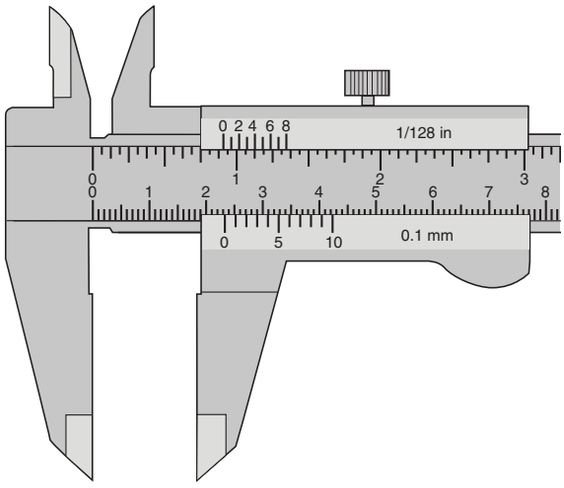

b.

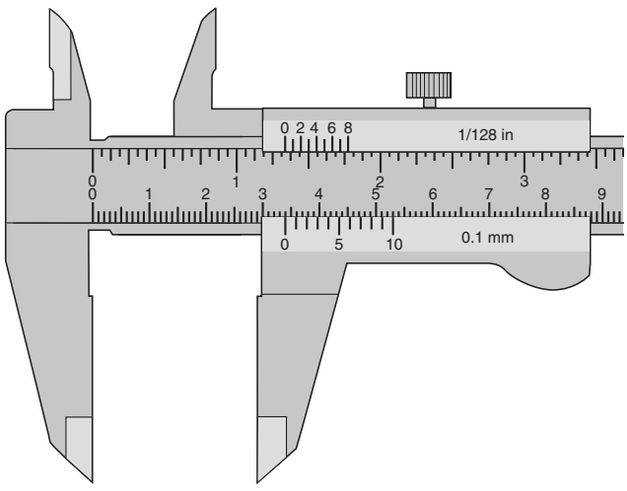

2.

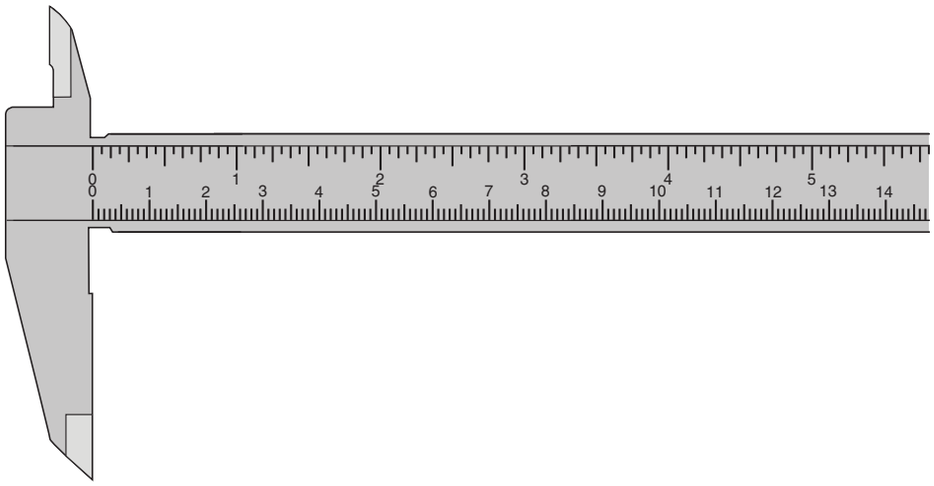

Sketch the vernier scale for a measurement of 4.91 cm on a calliper. Your sketch only needs to include where important lines will be.

☑ Compare your answers.

1. State the measurement shown on each of the following callipers.

a.

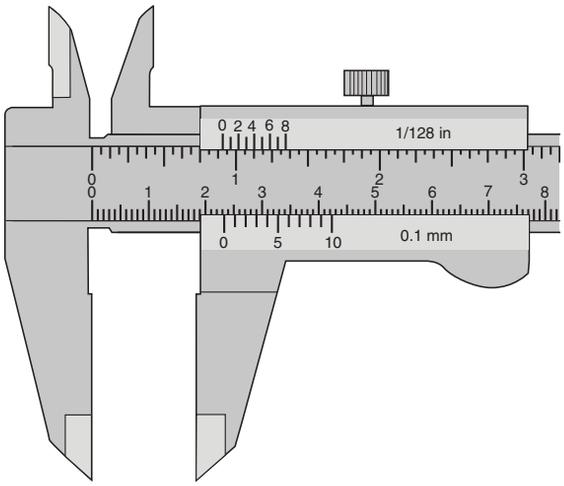

2.3 cm + 0.3 mm
2.3 cm + 0.03 cm
2.33 cm or 23.3 mm

b.

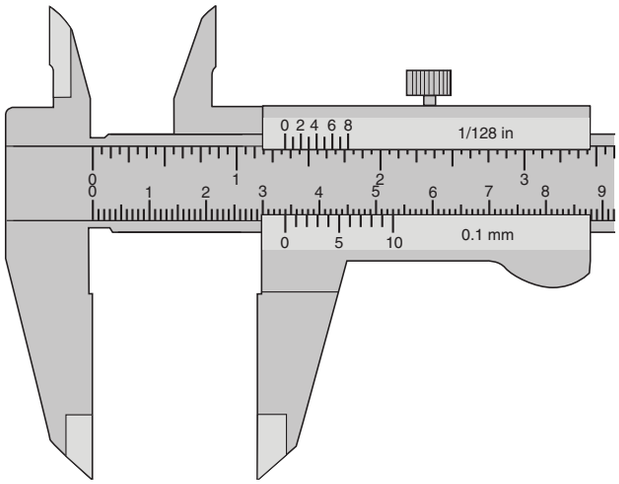

3.40 cm or 34.0 mm

2.

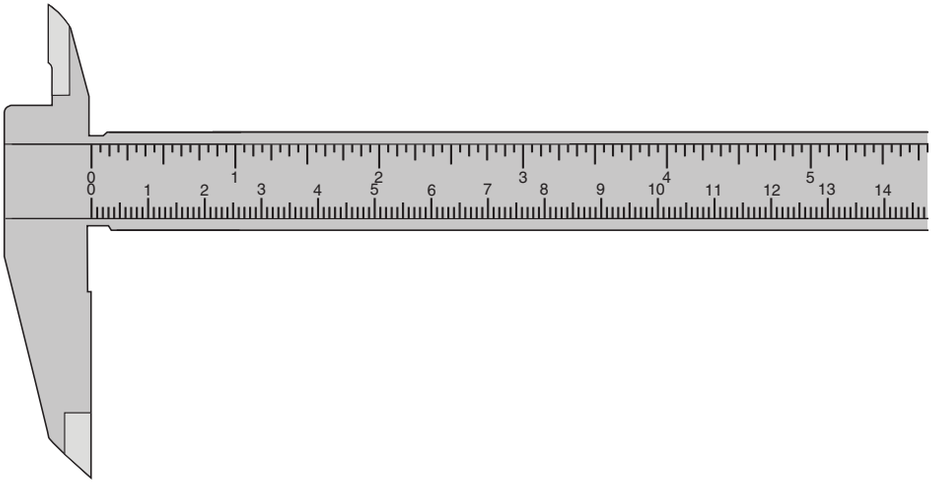

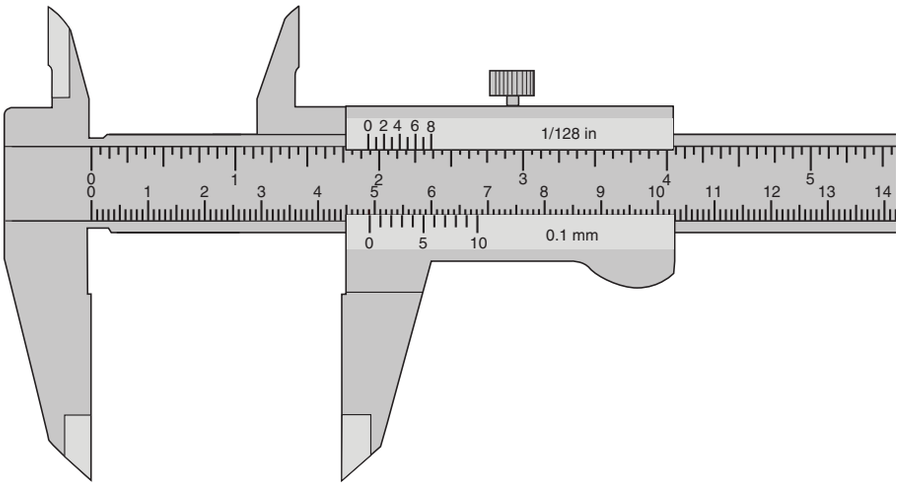

Sketch the vernier scale for a measurement of 4.91 cm on a calliper. Your sketch only needs to include where important lines will be.