Lesson 2

Parallel and Perpendicular Lines

1. Based on their appearances, label the following sets of lines as perpendicular, parallel, or neither.

Lines	Parallel, Perpendicular, or Neither
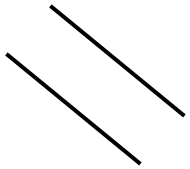	*parallel*
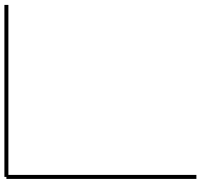	*perpendicular*
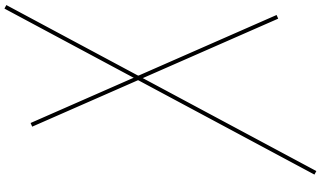	*neither*
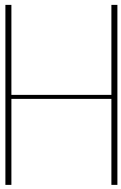	*parallel and perpendicular*